Name _____

Gears

Bicycle Gear	Number of Complete Revolutions	Partial Revolutions

Conclusions:
Which gear made the wheel turn the most? Why?

In which trial did the most force have to be applied to make the wheel spin? Least force?
Why do you think there is a difference?